**WS 12: Major Scales II** **Name _____**

1.

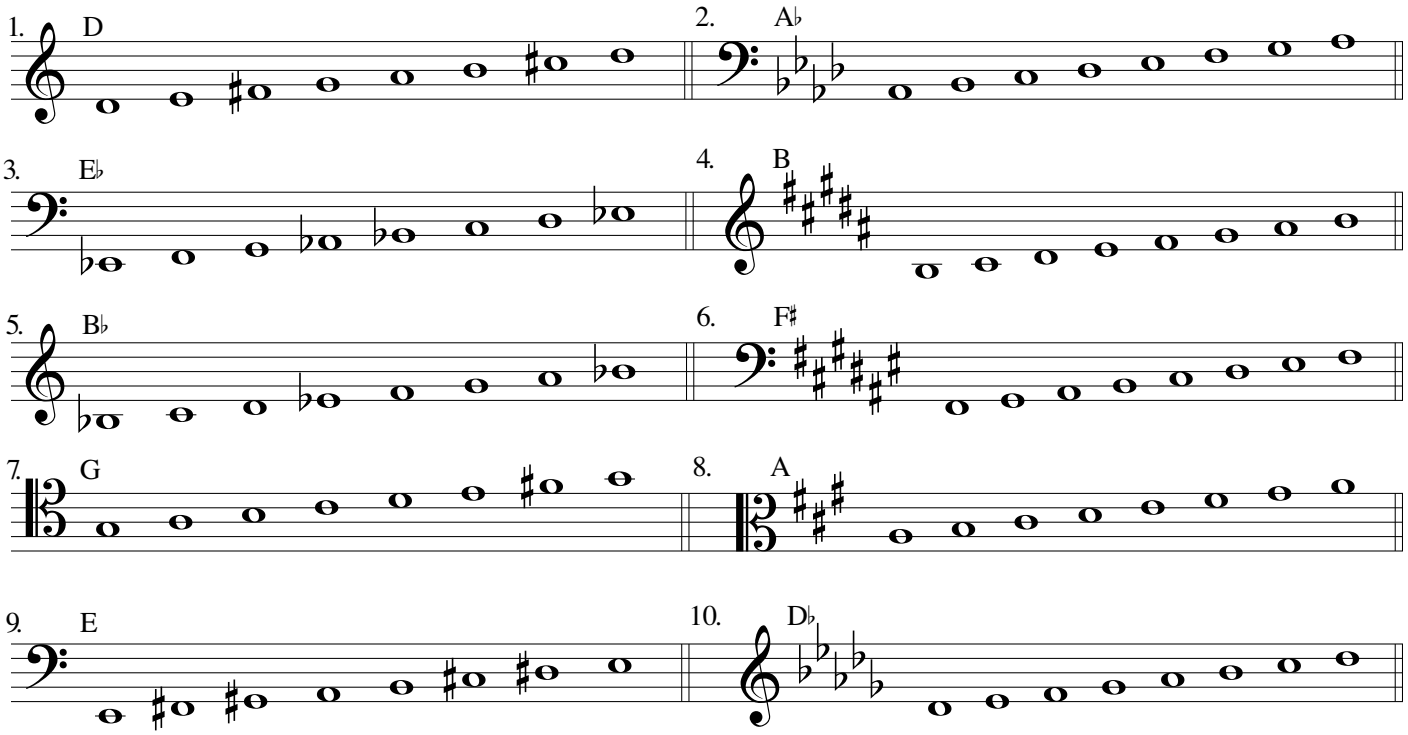

Notate the indicated major scale (for odd-numbered problems, **do not** use a key signature; for even-numbered problems, **do** use a key signature).

2.

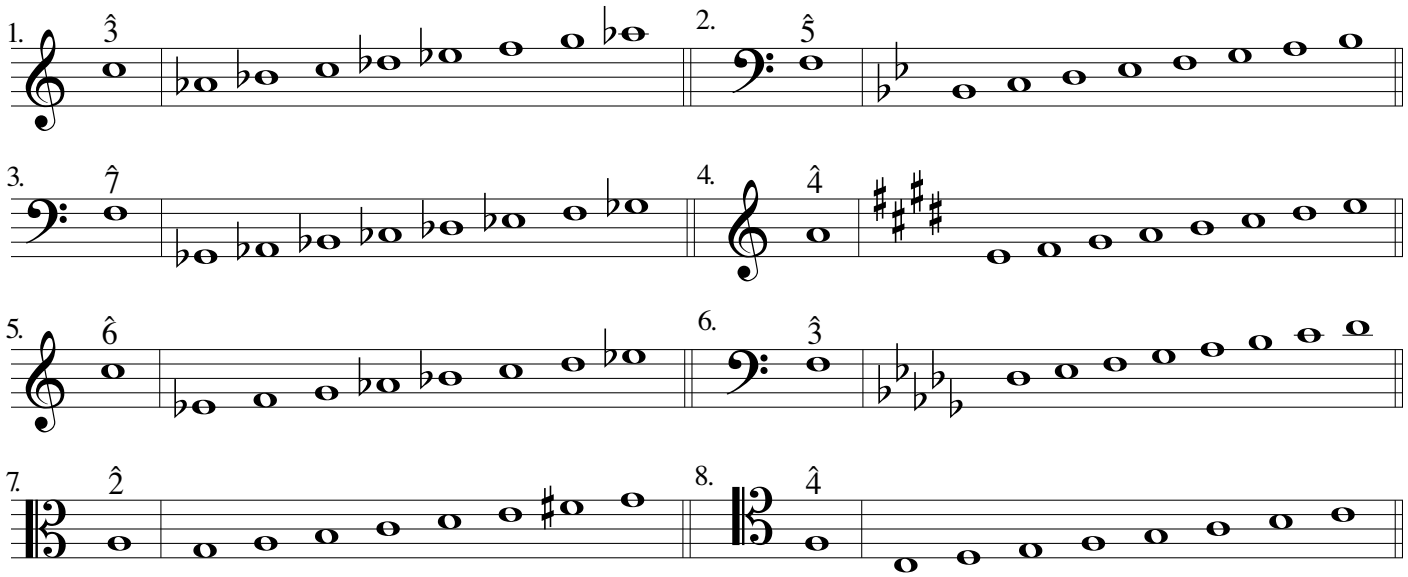

Notate the indicated major scale (for odd-numbered problems, **do not** use a key signature; for even-numbered problems, **do** use a key signature).