WS 15: Key Signatures in Minor **Name _____**

On the staves provided, notate the indicated key signatures.

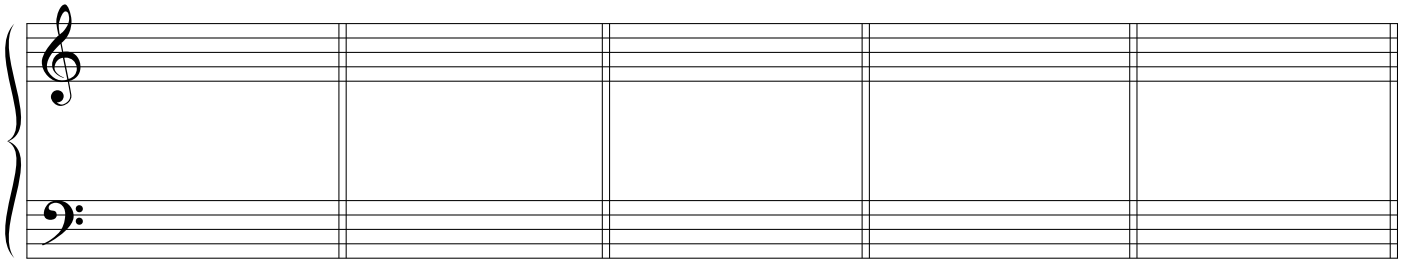

c♯ d f♯ b♭ e

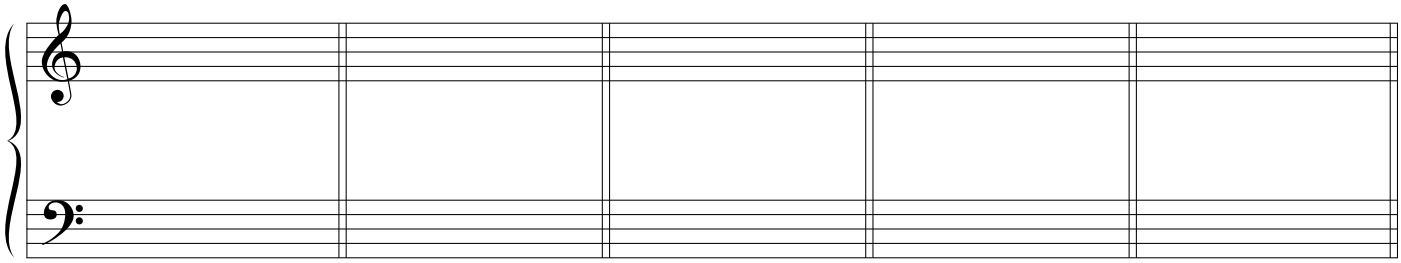

f a♯ a d♯ c

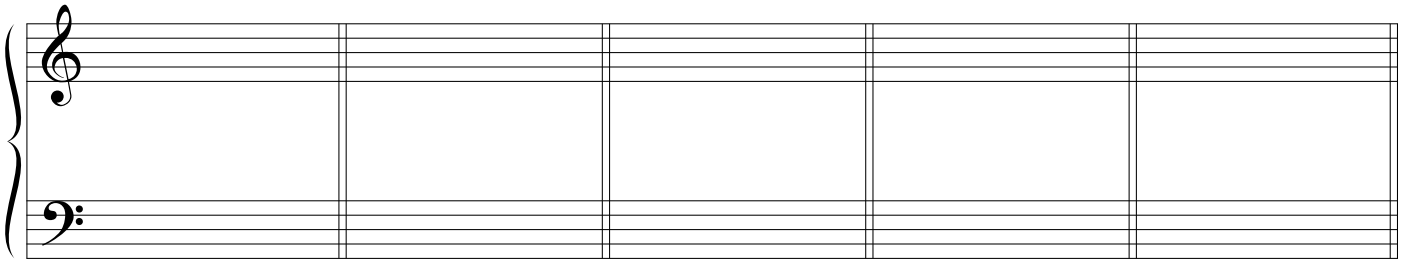

b g♯ a♭ e♭ g

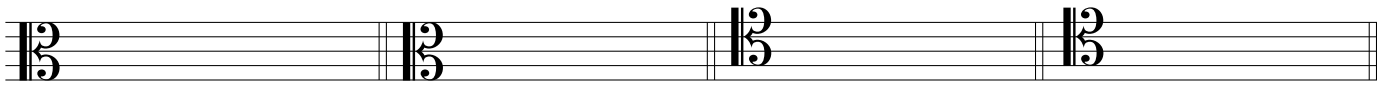

e♭ d♯ b♭ g♯